EXAMINATIONS COUNCIL OF ESWATINI
Eswatini Prevocational Certificate of Secondary Education

INFORMATION AND COMMUNICATION TECHNOLOGY **5924/01**

Paper 1 Multiple Choice **October/November 2022**

1 hour

Additional Material

Multiple choice Answer Grid

INSTRUCTIONS:

This paper consists of 40 multiple choice questions.

Four possible answers are given for each question. Choose the **best** answer and shade your choice in the oval under the correct letter in soft pencil **HB** on the separate multiple choice Answer Grid provided.

Read all questions carefully.

Answer **all** questions.

EXAMPLE:

41 Which one of the following is an output device?

A DVD RAM
B Buzzer
C Pen Drive
D Mouse

41	A	B	C	D
	○	●	○	○

For Examiner's Use	
Marks	

This document consists of **8** printed pages.

© ECESWA 2022

1 Which device is used to input alphanumeric data?

A Keyboard
B Memory stick
C Number pad
D Camera

2 Which of the following could cause an email could to remain in the sender's outbox?

A The sender did not specify the recipient's email address
B The recipient's email address was spelt incorrectly
C The sender was not connected to the internet at the time
D The recipient's mail box is full

3 Which hardware is used to connect a computer to a network?

A Chip card reader
B Hard disk drive
C Circuit board
D Network Interface card

4 Which of the following is an example of an internal hardware component?

A Keyboard
B Monitor
C Motherboard
D Mouse

5 Which of the following is the correct syntax for adding a comment in HTML?

A <!-- comment -->
B <!-comment ->
C /* comment */
D //* comment *//

6 Which one of the following is an example of magnetic storage?

A DVD RW
B Memory stick
C Hard disk
D SD Card

7 Fingerprints and facial recognition are examples for security access?

A Bio measurement
B Biometrics
C Computer System
D Smart weapon machinery

© ECESWA 2022

8 Which one of the following input devices can be used to mark a multiple choice question paper?

A MICR
B OCR
C OMR
D RFID

9 What is the relational operator <> used for?

A Decrease
B Exclude
C Include
D Increase

10 Which one of the following stages is the process of gathering information about a current system?

A Analysing
B Documentation
C Implementation
D Installing

11 Which one of the following can be used as a wild card when searching for a file?

A *
B @
C #
D $

12 Which are the three development layers that are used when creating a web page?

A Content, Behaviour, Presentation
B CSS, Behaviour, Presentation
C CSS, Content, Behaviour
D Content, CSS, Presentation

13 What does **bit** stands for in computer storage?

A Binary digit
B Binary instructions terminology
C Binary integrated technology
D Binary intermittent time

14 Which of the following methods is used to identify a phishing attack?

A Email does not require you to enter personal details
B The email is sent overnight
C The message says urgent action is required
D The email is a reply to one you sent

15 Which of the following keys can be used to create a link between two tables in a relational database?

A Foreign key to private key
B Primary key to foreign key
C Primary key to public key
D Public key to private key

16 Which of the following is a biometric security?

A Voice control
B Encryption
C Firewall
D Password

17 Which one of the following shows a function with a reference to another workbook?

A =SUMIF(!ExpensesA19)
B =SUMIF(budget.summary)
C =SUMIF(C2:E12)
D =SUMIF(MasterList!$D1$D10)

18 Which of the following devices is used to connect to the internet?

A Bridge
B Hub
C Router
D Scanner

19 Which one of the following is known as the global network of networks?

A Internet
B Intranet
C ARPAnet
D APRAnet

20 Which one of the following computers is portable?

A Desktop computer
B Laptop computer
C Supercomputer
D Mainframe

21 Where would a logo be placed in a presentation so that it appears on all slides?

A Master slide
B Slide layout
C Slide show
D Slide sorter

© ECESWA 2022

22 Which of the following is the full form of the image file format PNG?

A Pointable Network Graphic
B Portable Network Graphic
C Portable Neutral Graphic
D Printable Network Graphic

23 Which of the following is **not** a type of text alignment?

A Justified
B Left
C Middle
D Right

24 Which one of the following functions will count the cells containing the text cookie?

A =COUNTIF(B3:B10,&cookie)
B =COUNTIF(B3:B10,“cookie”)
C =COUNTIF(B3:B10,cookie)
D =COUNTIF(B3:B10=cookie)

25 Which of the following is a way of ensuring that even if the hardware fails, you will still be able to access your saved data?

A Format the computer
B Make sure data has a password
C Run anti-virus software
D Store data on cloud storage

26 Which of the following refers to a record in a flat file database?

A Attribute
B Column
C Criteria
D Row

27 In spreadsheet software, which one of the following cell addresses is included in the range C5:E7?

A C8
B D6
C D9
D E4

28

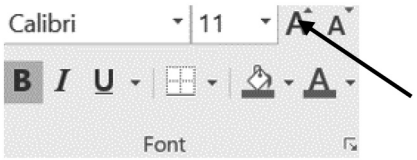

What will the text look like when you click the button selected?

A The selected text will be bold, Calibri, 10 pt
B The selected text will be highlighted, Calibri, 10 pt
C The selected text will be highlighted, Calibri, 12 pt
D The selected text will be bold, Calibri, 12 pt

29 Which of the following would be the most appropriate method of collecting a customer's personal details?

A Bar code reader
B Data entry form
C Magnetic ink character recognition
D Speech recognition

30 Which of the following is the best way of protecting computers and data they contain?

A Audit control
B Computer monitoring
C Computer security
D Electronic policing

31

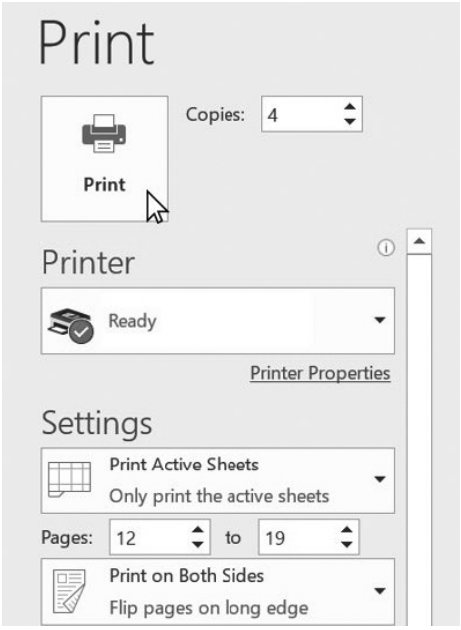

You just clicked the Print button. How many sheets will you find on the printer?

A 4
B 8
C 16
D 24

32 Which of the following should be considered when designing a data capture form?

i. A mixture of serif fonts
ii. Required fields
iii. Company logo
iv. Appropriate controls

A i. and ii.
B ii. and iii.
C i. and iv.
D ii. and iv.

33 Which one of the following can be used as a primary key?

A Address
B Date of birth
C Last name
D Personal ID

34 Which one of the following is the main function of spreadsheet software?

A Calculations
B Filing
C Printing
D Sorting

35 Which one of the following does BIOS load?

A Application software
B Compiler
C Interpreter
D Operating system

36 Which of the following is used to view web pages?

A Protocol
B Search engine
C Web browser
D Web server

37 Which one of the following is the keyboard shortcut key for paste?

A Ctrl + O
B Ctrl + P
C Ctrl + S
D Ctrl + V

38 Which of the following can you drag or double-click to change the width of a column?

A Cell pointer
B Column marker
C Fill handle
D Formula bar

39 Which one of the following refers to a network that could cover a relatively small area?

A Global area network
B Local area network
C Small area network
D Wide area network

40 Which of the following is a technology that allows telephone calls to be made over the internet?

A CDMA
B GSM
C Modem
D VoIP

Permission to reproduce items where third-party owned material protected by copyright is included has been sought and cleared where possible. Every reasonable effort has been made by the publisher (ECESWA) to trace copyright holders, but if any items requiring clearance have unwittingly been included, the publisher will be pleased to make amends at the earliest possible opportunity.

© ECESWA 2022